© Hatier 2016 • Reproduction autorisée pour une classe seulement.

Carré et angle droit (1)

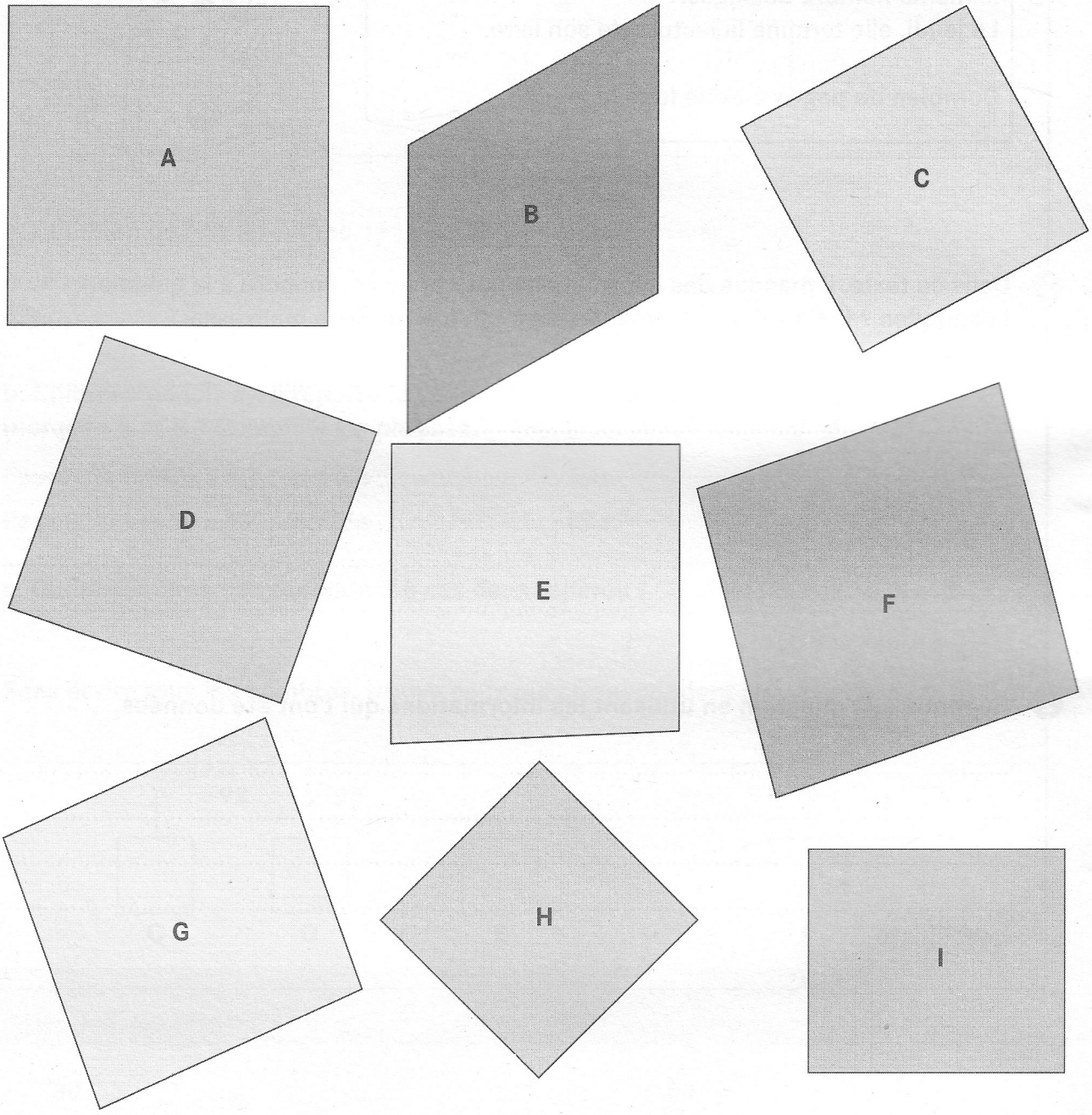

1 Parmi ces quadrilatères, quels sont les carrés ?
Tu peux utiliser un double décimètre et un gabarit carré.

2 À quoi reconnais-tu qu'un quadrilatère est un carré ?
Avec ton voisin, écrivez votre réponse.

.....

.....

.....

.....